Inhaltsverzeichnis

Vorwort 2

Vorbemerkungen 3

Zählen / Ziffern in die richtige Reihenfolge bringen 4

Tabellen ausfüllen 12

Mächtigkeit von Mengen vergleichen / Größer-Kleiner-Relation . . 17

Mengen einkreisen 23

Größen unterscheiden 26

Formen / Formen – Farben – Ziffern 28

Mengen-Ziffern-Zuordnung 31

Ziffer-Zahl-Zuordnung 37

Farbfolgen und bunte Ketten 40

Plus- und Minusgeschichten 42

Formen spiegeln 46

BVK • Katrin Stuhlsatz: Kinder fit machen für die Schule – Mathematik

Vroni hat viel Hunger. Sie frisst die größere Menge.

○ Kreise ein.

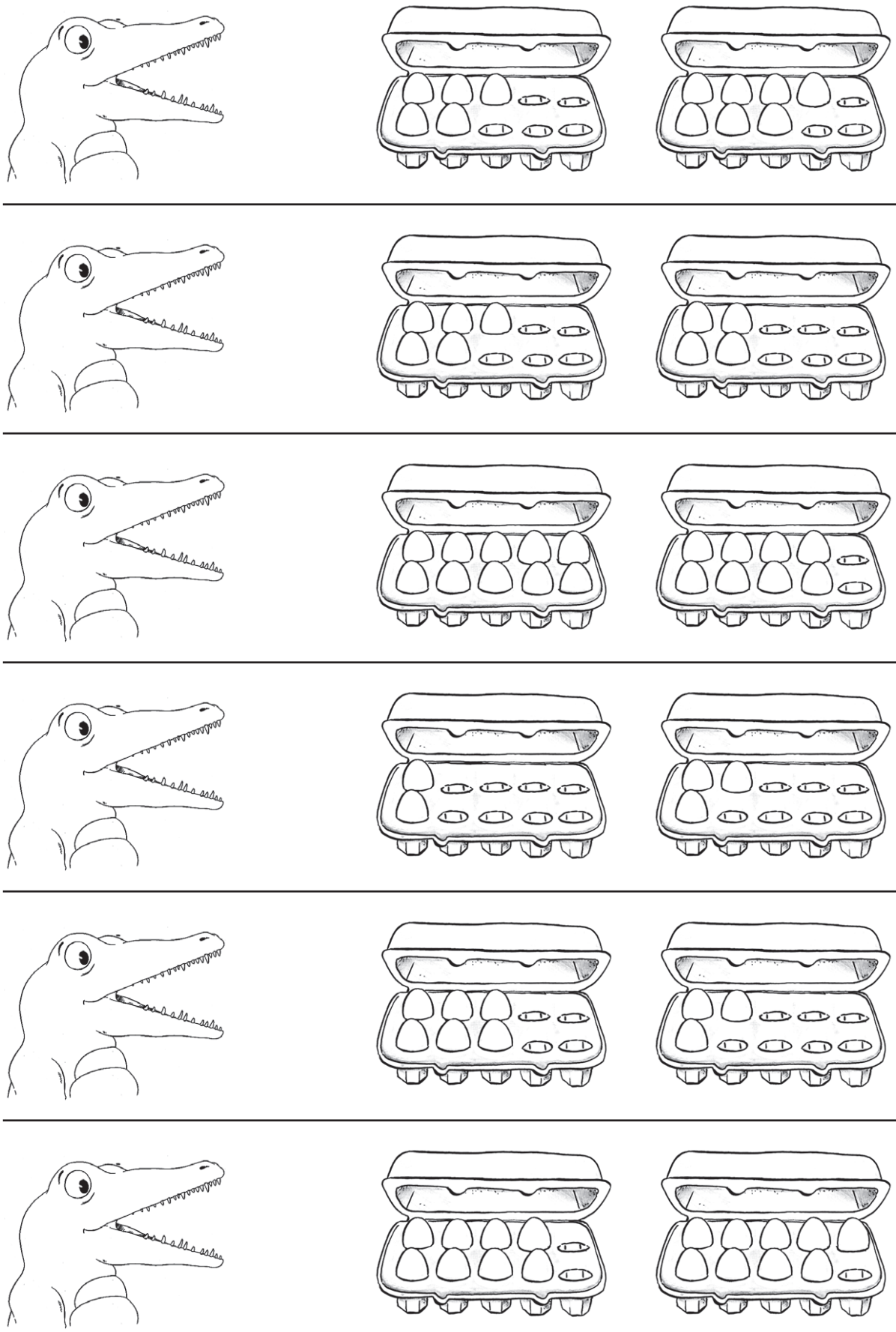

Male die richtige Menge Monde.

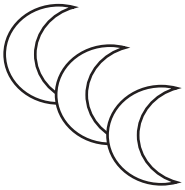

3 ☾	
2 ☾	
1 ☾	
4 ☾	
8 ☾	
7 ☾	
9 ☾	
5 ☾	
6 ☾	
10 ☾	

BVK • Katrin Stuhlsatz: Kinder fit machen für die Schule – Mathematik

Wie viele Kekse liegen in dem Kasten?
Male die richtige Zahl an.

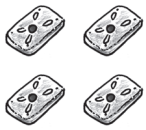

4

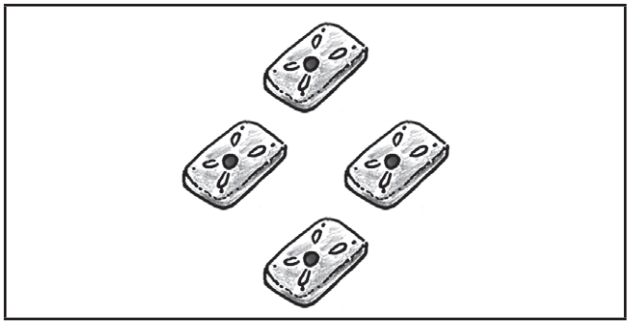

7 4

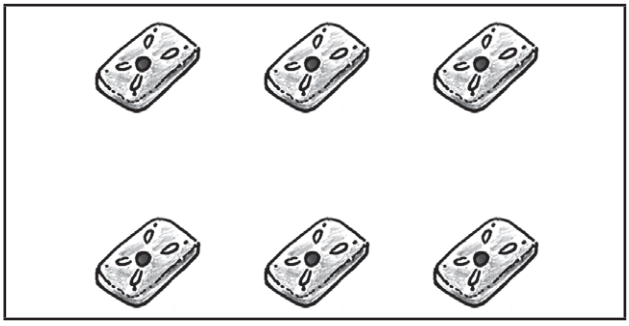

6 3

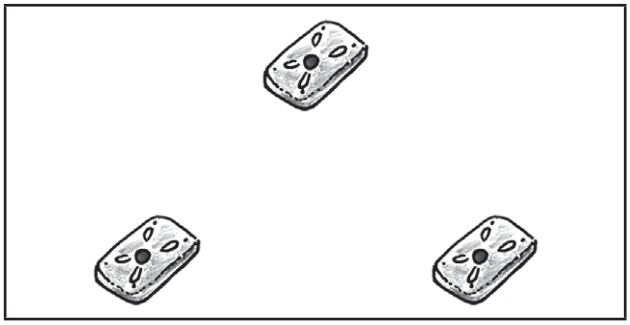

1 3

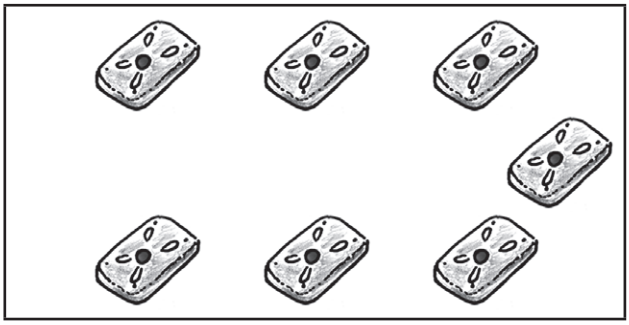

7 4

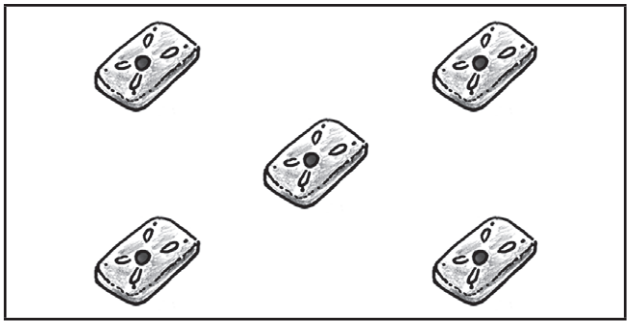

9 5

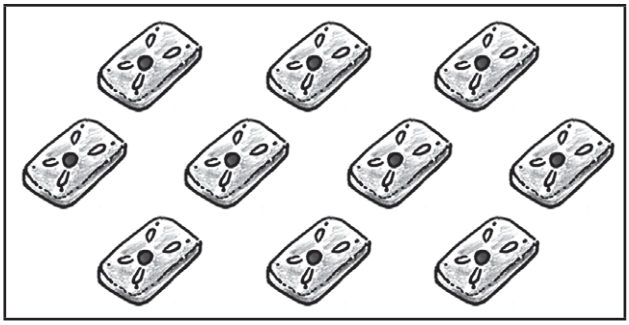

6 10

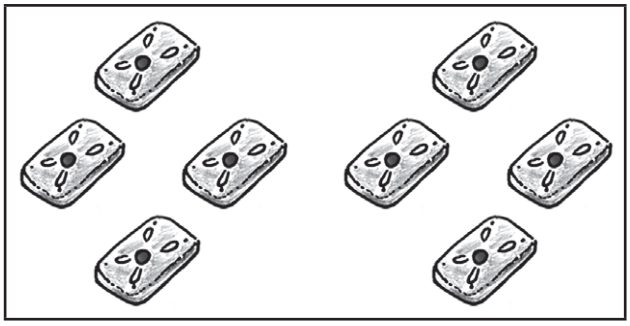

3 8

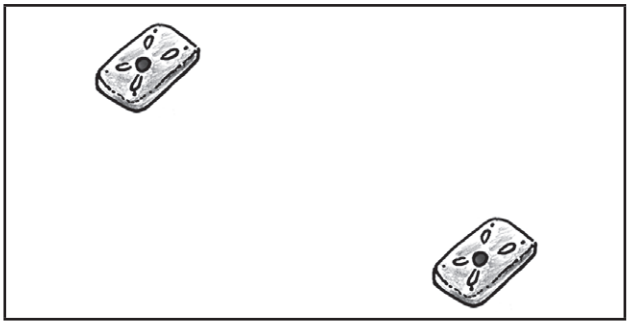

2 7

BVK • Katrin Stuhlsatz: Kinder fit machen für die Schule – Mathematik

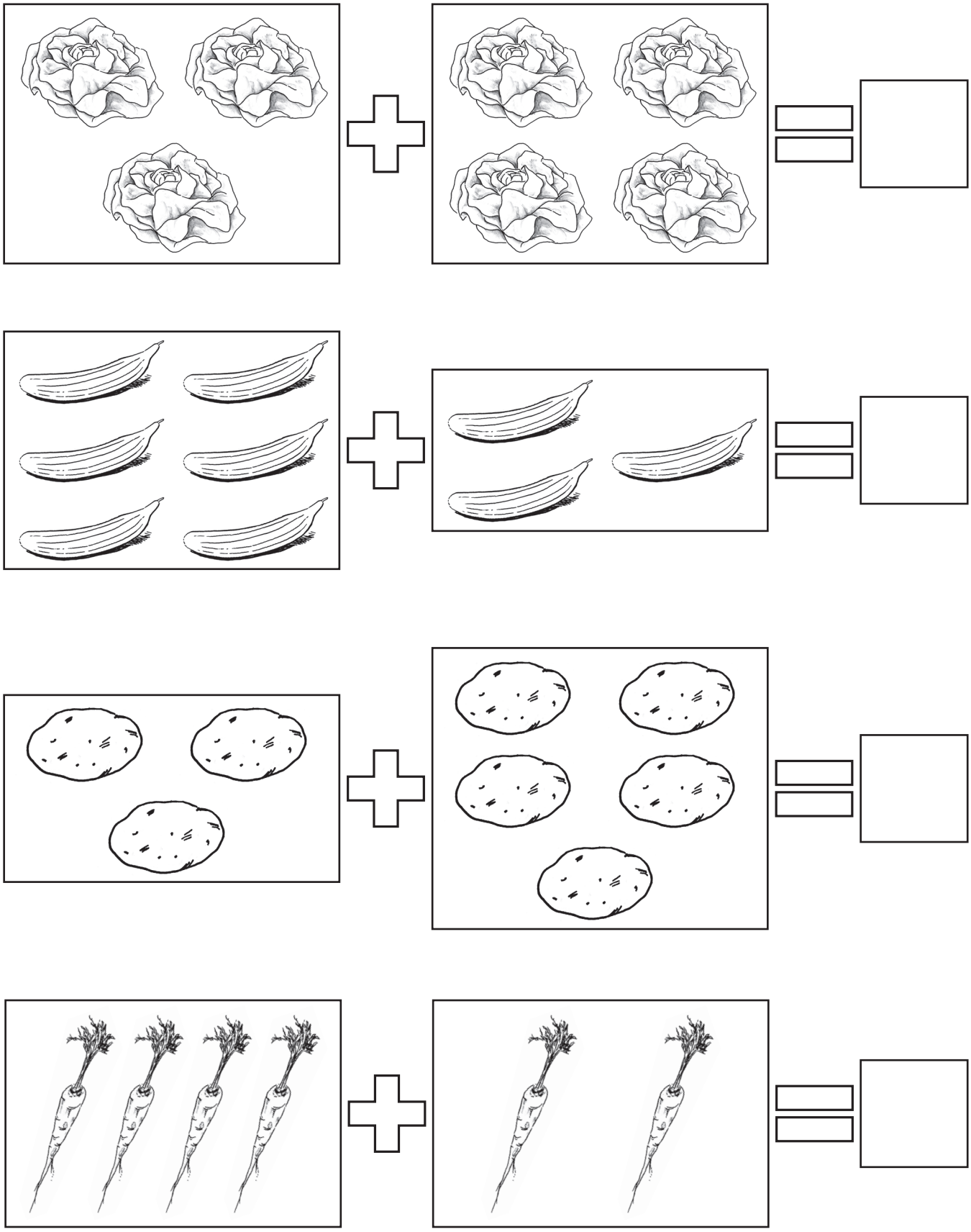

Peter und Petra kaufen ein.
Wie viel Gemüse haben sie zusammen? Zähle.

BVK • Katrin Stuhlsatz: Kinder fit machen für die Schule – Mathematik